BASANT VALLEY PUBLIC SCHOOL
SECTOR-46, GURUGRAM

SUMMER HOLIDAY HOMEWORK
SESSION-2020-21

CLASS-3

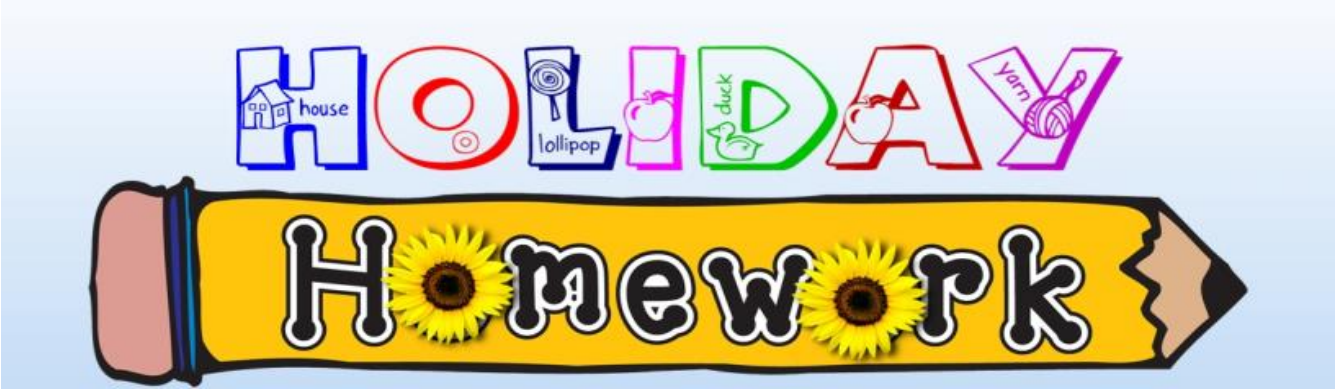

Dear parents,

"When the going gets tough, and tough gets going". When the situation becomes difficult, strong people are able to step up and handle it. We at BVPS-46, have a firm belief that our dear students too are strong individuals and are going to make the best of their time during this pandemic. To channelize their energies in the most constructive way and to foster their imagination further, we want them to look deep within and also understand and know the people and things around them better when they are still within their sweet abodes.

Keeping this in mind, we have designed the Holiday Homework which help to create a nurturing and creative environment for your child. It would teach your children to work independently and would improve their basic academic skills, such as reading, writing, and spellings and would help them develop personal skills and time management.

Note –

- Last Date of Submission of Holiday Homework – 1st day of School reopening.

Hope you and your loved ones are in a cheerful position and coping well through these strange unprecedented times.

Some of the suggested activities for your child are –

1. Get up early in the morning and see the rising sun.
2. Feel the fresh air take a deep breath and do breathing exercise.
3. Hear the birds chirping.
4. Water the plants and feed the birds.

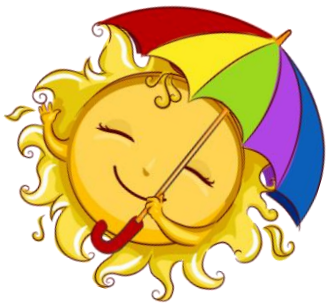

Tips for summer Break

Do's	Don'ts
1. Always start your day with prayers	1. Don't watch TV for long hours
2. Drink lots of liquids like water, juice etc.	2. Don't eat junk food.
3. Help your parents at home by putting your things in place.	3. Don't play in Sun.
4. Wish your elders and guests.	
5. Always use these words – Thank you, sorry, please, Excuse me.	

General Instructions

1) Bring Holidays Homework in a beautifully decorated folder.
2) Parents are requested to only guide their children while doing the assignment.
3) Project Homework will be assessed on the basis of neatness, creativity and originality of ideas.

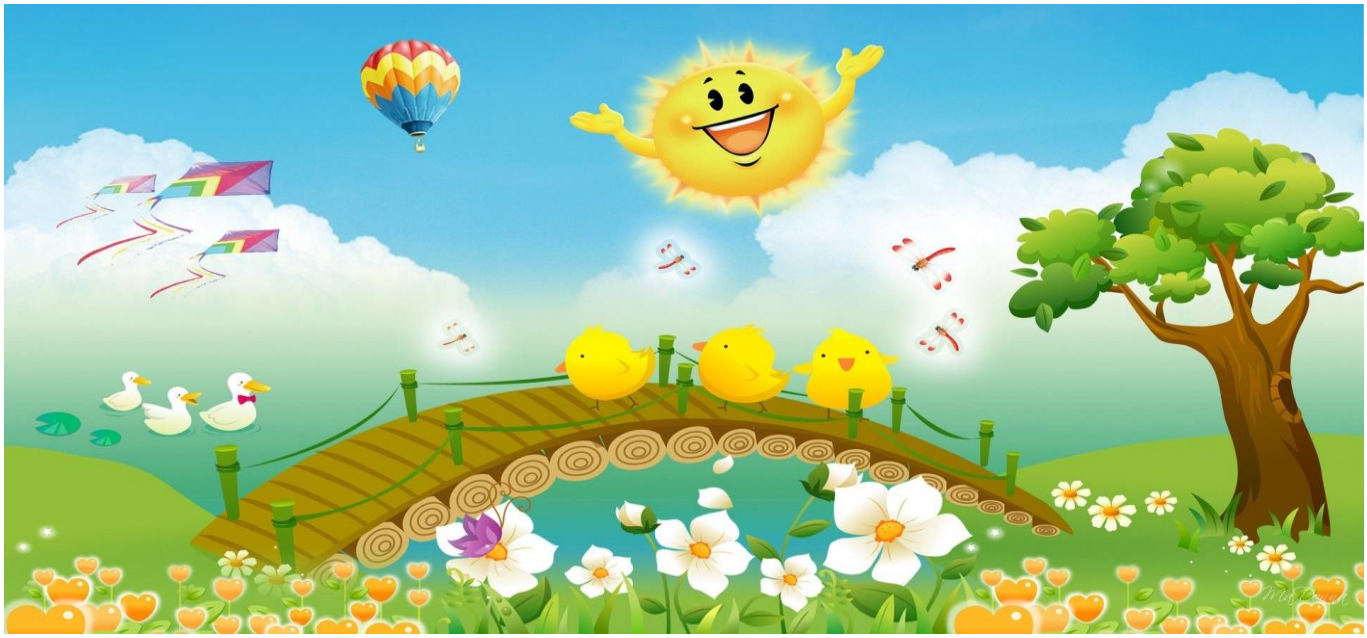

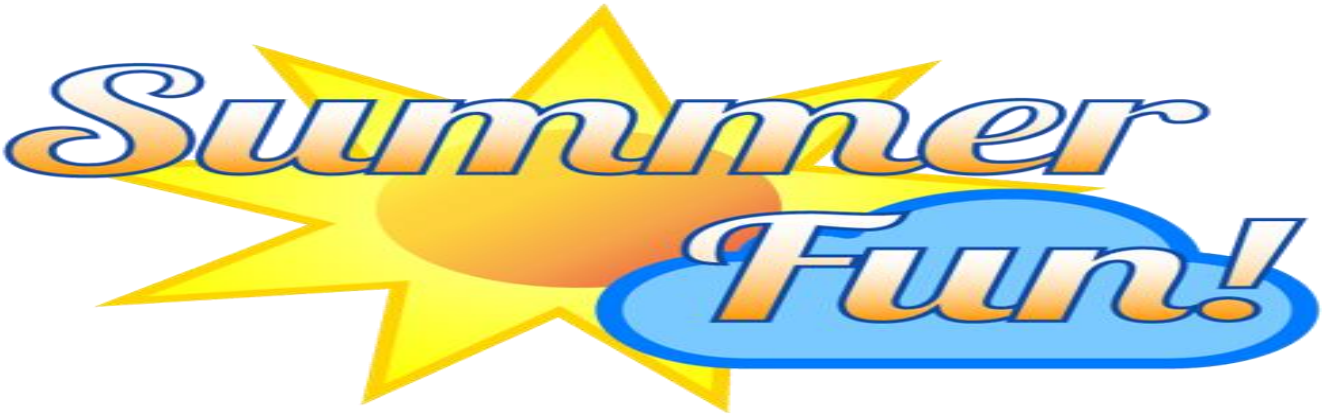

S.S.T.

1. **On an A3 Size Sheet, Draw an Indian flag and Write 5 to 6 lines about it.**

2. **Write the names of States of India and learn them.**

3. **Learn all the Chapters done in the class.**

MATHS

WORKSHEET - 1

1) **Fill in the blanks.**
   a) The answer we get after subtracting two numbers is called_____
   b) The number from which it is to be subtracted is called _____.
   c) _____- 1 =7391
   d) When we subtract 0 from a number we get_____.
   e) 69+_____ = 100.
   f) Number before 9,900 is _____
   g) 45370 x _____ = 45370
   h) 10+10+10 = _____ x 10
   i) The result after multiplication is called _____.

2) **How much is 5426 less than 8524?**

3) **How many wheels are required to make 473 cars?**

4) **Find the product of face value of two 7s in 7275.**

5) **Find the product of:**
   a) 115 and 75
   b) 142 and29
6) **Subtract**
   a) 1432 from 9130.
   b) 4147 from 7317.
7) **Two containers have 3478 L and 5644 L of milk respectively, find which container has more milk and by how much?**

8) **6,231 people went to a beach. Each person collected 17 shells. How many shells were collected in all?**

WORKSHEET-2

1) **Fill in the blanks:**
   a) The number to be subtracted is called _____.
   b) A number – its predecessor = _____.
   c) The difference of place value and face value of 8 in 2578 is _____.
   d) 9197 – 9197 = _____
   e) 9999 – 999 = _____
   f) 1000 less than 4258 is _____
   g) 7 x 3000 = _____
   h) 2118 x 1 = _____
   i) 9+9+9+9+9+9+9 = _____ x 9
2) **What should be subtracted from the greatest 4 digit number to get the greatest 3 digit number?**
3) **By what number should we multiply 6 to get 4200?**
4) **Find the product of greatest 2 and 3 digit number.**
5) **Find the difference between greatest and smallest 4 digit number.**
6) **What should be added to 3414 to make it 8524?**
7) **Subtract:**
   a) 4,147 from 13,947
   b) 5,689 from 61,665
8) **The sum of two numbers is 7844. If one of the number is 3524, then find the second number.**
9) **Find the product of:**
   a) 4,146 and 13.
   b) 793 and 99.
   c) 560 and 100

WORKSHEET- 3

1) **Fill in the blanks.**
   a) Subtrahend – difference= _____.
   b) Seven thousand twelve- Two thousand thirteen = _____.
   c) 851 is _____ less than 5,651.
   d) By how much is 9880 greater than 4,281?
   e) 5,000 less than 99,999 is _____.
   f) The product is always _____ than multiplier and multiplicand.
   g) 38 x _____ = 38000
2) **Find the difference between the successor of 9309 and the predecessor of 4570.**
3) **Find the difference between the greatest and least 4 digit numbers formed using the digits 9,3,0,4.**
4) **From the sum of 52,469 and 3242 subtract 14,246.**
5) **In an election the winning party got 54,896 votes. The losing party got 18,999 votes less. How many votes did the losing party get?**
6) **Find the product of place value of two 3s in 43,013.**
7) **Find the product of the place value and face value of 7 in number 87,504.**
8) **Three thousand four hundred twenty one is added to itself twenty five times. What is the number we get?**
9) **For a group competition, 136 children were there in each group. How many children will be there in 29 such groups?**
10) **Find the value of:**
    a) 1000 less than 93,735
    b) 10,000 less than 72,032
    c) 93,274 – 8,342
    d) 4,147 x 34.
    e) 7,890 x 23.

WORKSHEET- 4

1) **Write the greatest and the smallest 4 digit number formed using 7, 0, 6, 5.**
2) **A school library has 98,572 English books and 98,872 Math books. Write both these numbers in words? Also, write the subject which is more in number?**
3) **Find the sum of largest 2 digit number and smallest 3 digit number.**
4) **927 + 1728 has which number at hundreds place?**
5) **Which number is 6 more than 1096?**
6) **Find the sum of the successor of the largest 4 digit number and predecessor of the smallest 5 digit number.**
7) **Form the smallest and largest 3 digit number using 3, 6, 9 and find their sum?**

COMPUTER

- Learn Chapter-1 (How does a computer work?) And Chapter-2 (Hardware and software).

PROJECT WORK

- Given below are some Machines. Write the input, processing and output stages of the following machines. Collect the pictures of these machines from newspapers and magazines and paste them on sheet of chart paper.
  a) Calculator
  b) Music system
  c) Sharpener
  d) Toaster
  e) Washing Machine

OR

- Make a collage of hardware and software related pictures.

WORKSHEET

Identify the following input devices

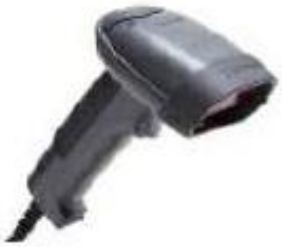

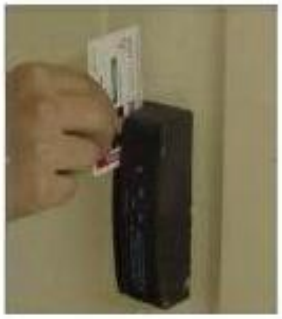

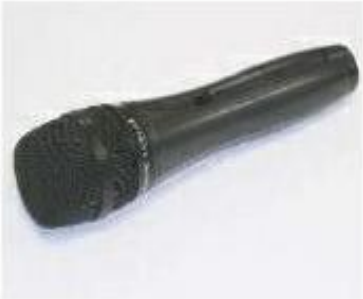

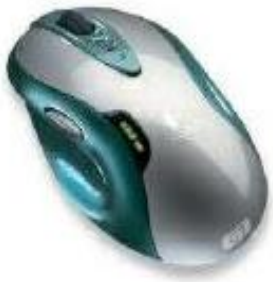

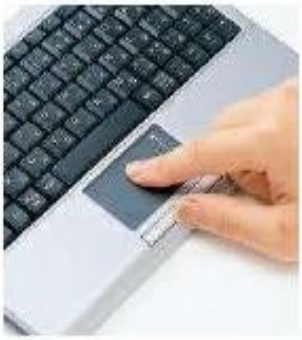

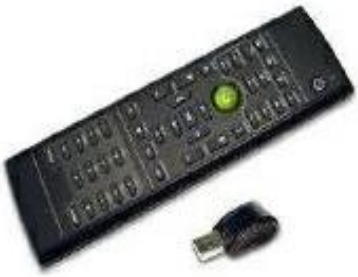

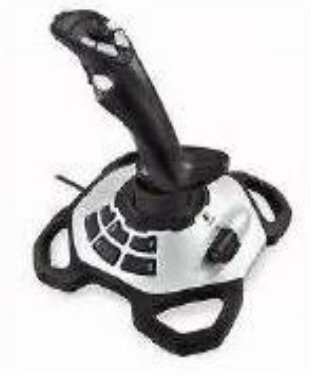

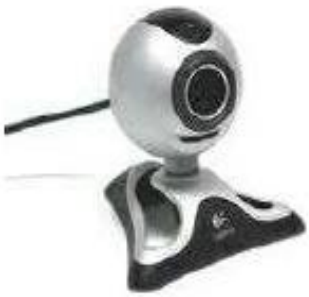

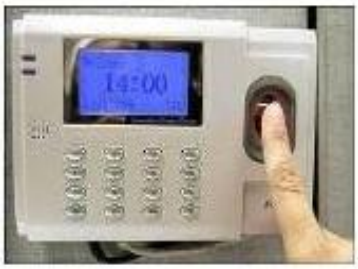

हिन्दी

- २० सुलेख लिखो।
- वितान पाठ-१ से पाठ-३ याद करो।
- दूसरे व तीसरे पाठ में से पाँच-पाँच नामवाले व कामवाले शब्द छाँटकर लिखिए :-

	नामवाले शब्द	**कामवाले शब्द**
पाठ-२		
पाठ-३		

- निम्न प्रशनों के उत्तर दीजिये।

(क) म से एक पक्षी का नाम –

(ख) श से एक जगह का नाम –

(ग) ज से एक मिठाई का नाम –

(घ) ब से एक सब्ज़ी का नाम –

(ङ) अं से एक फल का नाम –

(च) च से एक जानवर का नाम –

(छ) स से एक दिन का नाम –

(ज) प से एक शरीर के अंग का नाम –

➢ A4 Size Sheet में 1 से 30 तक हिन्दी अंको व शब्दों में गिनती लिखो।

अपठित गद्यांश

एक बार एक छोटी - सी तितली बाग में इधर - उधर फूलों पर मंडरा रही थी। तितली के पंख बहुत कोमल और रंग - बिरंगे थे। उसके छह पैर थे। तितली फूलों का रस पी रही थी। वह हम बच्चों को बहुत अच्छी लगी। सचमुच ,तितली बाग़ की रानी कहलाती है।

क) तितली फूलों पर कहाँ मंडरा रही थी ?

_____

_____

ख) तितली के पंख कैसे होते हैं?

_____

_____

ग) बाग़ की रानी कौन कहलाती है ?

_____

_____

घ) खाली स्थान भरिए -

तितली के छह ———————— थे।

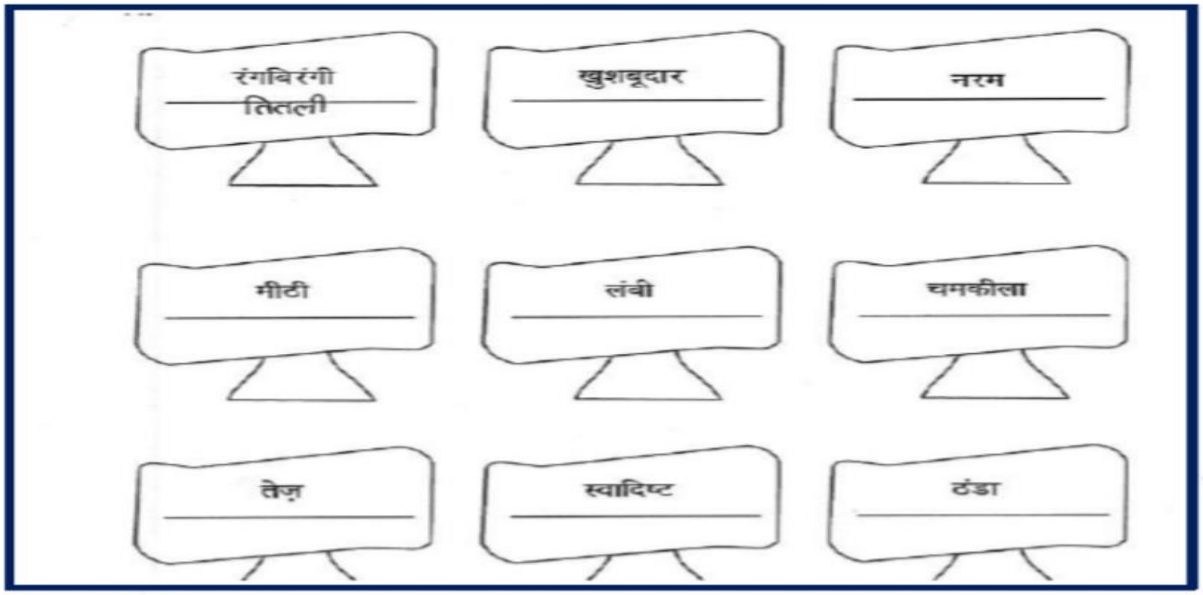

➢ दिए गए शब्दों को पढ़े और उनके निचे उनसे जुड़े हुए नाम वाले शब्द लिखें।

SCIENCE

- Revise Chapter 1 to 4 thoroughly.
- Do worksheets given below.

WORKSHEET-1

I.

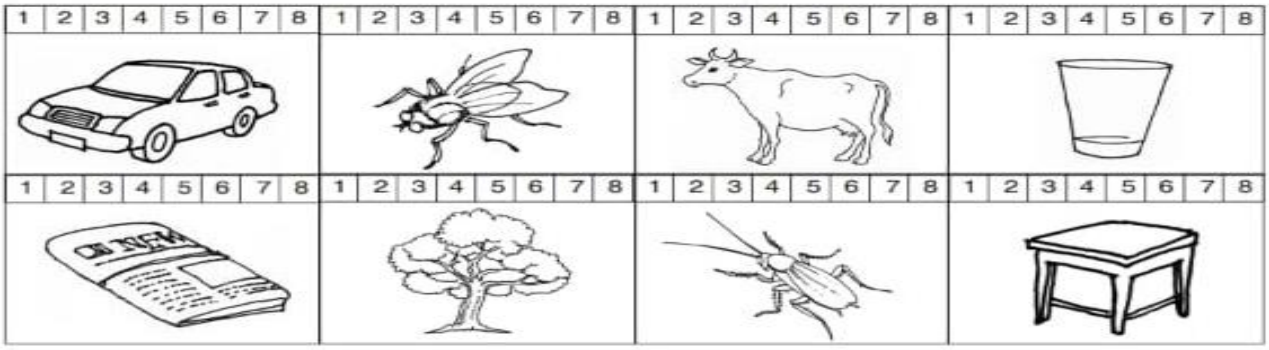

Some things are given in the chart below. A list of eight features is also given. From the list, select the correct features for each object and colour the boxes green. Write whether it is a living or a non-living thing.

1. It needs food and water.
2. It needs air.
3. It produces young ones.
4. It moves.
5. It does not need food and water.
6. It does not need air.
7. It does not produce young ones.
8. It does not move.

II. Which aspect of a living thing does the following description indicate? Write in the space provided.

1. A seed becomes a plant in 10 days.
   All living things grow.
2. Smell of sugar attracts ants.
   _____
3. When too much light falls on your eyes, you close your eyes.
   _____
4. Dogs give birth to puppies.
   _____
5. My pet cat died yesterday.
   _____
6. My dog runs fast.
   _____
7. My pet cat loves to eat fish.
   _____
8. Fish lives in water.
   _____
9. My elder brother is taller than me.
   _____
10. I breathe through my lungs.

WORKSHEET-2

Fill in the blanks.

I am a peacock, and I like to eat lizards and seeds. I am a/an _____	I am a vulture, and I love to eat small animals. I am a/an _____	I am a goat. I eat only plant parts. I am a/an _____

Classify the animals given in the list below according to what they eat.

• peacock • dragonfly • ladybird beetle • snake • horse • bear • shark • cow • catfish • frog • crocodile • tiger • giraffe • lion • hummingbird • fox • butterfly • grasshopper • owl • bee • deer • rabbit • gorilla • rhinoceros • eagle

Herbivores	Carnivores	Omnivores

Match the birds with their food.

A	B
1. Parrot	a. honey
2. Peacock	b. small animals
3. Pigeon	c. fruits
4. Pelican	d. seeds and worms
5. Sparrow	e. fish
6. Toucan	f. grain
7. Eagle	g. lizards and plant parts
8. Hummingbird	h. nuts and fruits

Answer the following:

1. Describe the body features of a bird.
2. Explain with examples how the beak of a bird depends on the food it eats.
3. How do birds depend on plants?
4. Differentiate between the different types of feathers in birds.
5. Why do eagles have talons?

Complete the following sentences.

1. A tomato is a herb. It has a _____, _____ stem.
2. A mango tree and a bean plant have _____ roots.
3. Grasses have _____ roots.
4. A leaf has many small pores called _____.
5. The _____ hold the plant firmly to the _____.
6. _____ enters the leaves through the stomata.
7. The _____ make food for the plant.
8. Seeds have a _____ in them.
9. Flowers differ in _____, _____ and _____.
10. Flowers give rise to _____.

ENGLISH

1. Write 10 pairs of Homophones.
2. Draw the picture of the rabbit that Alice dreamt and describe its appearance.
3. Write a few lines on the topics given below:
   a) My Mother
   b) The place I like to visit
4. Do worksheets given below.

Articles

A. <u>Underline</u> the articles in the sentences given below.

1. He won the first prize for swimming.
2. I saw a monkey in the park.
3. The Taj Mahal is in Agra.
4. Shalini was born in Delhi but she lives in the United States now.
5. They went for a stroll in the garden.

B. Fill in the blanks with suitable articles.

1. I saw _____ tiger at _____ zoo.
2. I caught _____ fish in _____ lake.
3. _____ cat is running after _____ mouse.
4. All _____ planets in _____ solar system revolve around _____ sun.
5. We went to see _____ concert yesterday.

The Sentence

Rearrange the group of words to frame a proper sentence. Punctuate them correctly.

1. on Raj will jogging go for Wednesday
2. eating she an is orange
3. can bike a ride i
4. is the my in teacher bus
5. do the have football you (Make it a question)
6. learn we school in
7. today relative the coming are (Make it a question)
8. Ram a had cows herd of
9. playing is she football
10. saved the the computer documents on are

Is, am, are

Fill in the blanks with 'is', 'am', or 'are'.

1. His name..... Suraj.
2. I ..... ten years old.
3. Tigers ..... wild animals. They should not be kept in cages.
4. We ..... going to the beach in the evening.
5. She ..... my best friend.
6. Can we go for a movie? I ..... feeling bored.
7. My mother ..... the best cook in the world!
8. Radha and Meghna ..... coming to my house.
9. My sister and I ..... going for a walk.
10. I ..... sick. I can't go to school today.

Singular and Plural Nouns

Fill in the blanks with the plural forms of the nouns.

1. Sameer owns a few _____. (dog)
2. She is the smartest among Ria's five _____. (child)
3. The farmer's _____ were grazing in the field. (sheep)
4. I went to the dentist to get my _____ cleaned. (tooth)
5. My mother is worried about _____ in the kitchen. (mouse)
6. She dreamed of _____ and _____ (fairy, elf).
7. Raj likes his sandwich sliced into two _____. (half)
8. Many _____ were stolen from her house. (tomato)
9. The police have warned us against four _____ roaming the streets. (thief)
10. Kara has invitations to multiple _____ tonight. (party)

HOMOPHONES

Read the sentences and circle the correct word.

1. I saw a _____ on the floor. (be, bee)

2. The wind _____ the leaves. (blue, blew)

3. I will _____- my friend at the game. (meat, meet)

4. He will play the _____ in the second play. (role, roll)

5. What did you _____ at the store? (buy, by, bye)

6. It would be nice to have _____ in the world. (piece, peace)

7. It will be a _____ day today. (fare, fair)

8. You should never _____ to your parents. (lye, lie)

9. Do you like to eat _____? (beats, beets)

10. I have _____ that movie before. (scene, seen)

Read the short story and answer the following questions:

The Paint

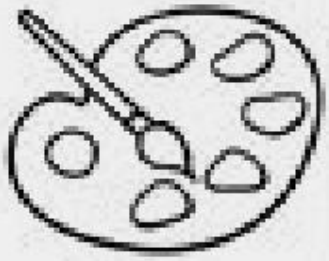

Paige loves to paint pictures. She got a new set of paints in the mail. She painted many pictures. With the pink paint, she painted a brain. With the blue paint, she painted rain. With the yellow paint, she painted a big sail. With the brown paint, she painted a big snail. The paint dripped. "Oh, no!" said Paige. "I got a big stain on my shirt!" ☺ ☺ ☺

① Where did Paige get the paint?

_____

② What did she paint with the color pink?

_____

③ What got stained by the paint?

_____

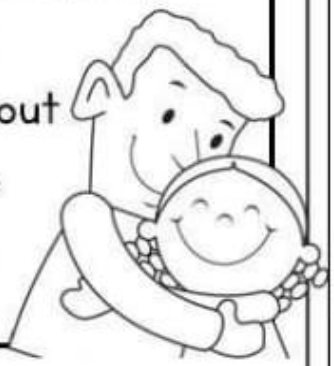

Read the short story and answer the following questions:

When Dad Came Home

My dad is a soldier. He goes to training camp every few months. I do not like when he goes to camp because I do not get to see him for a long time. When my dad does come home, he always surprises me. Today, I was at my Spelling Bee at school. I was nervous because I was not a very good speller. When it was my turn, I stood up. My teacher said, "Sara, your word is 'grateful'." I thought that I could never spell that. I was about to give up when I saw my dad in the crowd. He gave me two thumbs up. So I did my best and spelled 'g-r-a-t-e-f-u-l' just for him!

1. Where has Sara's dad been?

_____

_____

2. Why did Sara's teacher ask her to spell grateful?

_____

_____

3. What made Sara spell the word right?

_____

_____

STAY HOME! STAY SAFE!